Name: _____

9.6 Segments Related to a Circle

Past due on: _____ Period: _____

Use the appropriate Power Theorem to set up and solve an equation to find the value of x (that makes sense).

1.

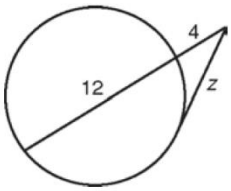

2.

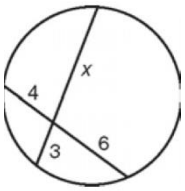

3.

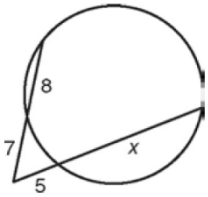

4.

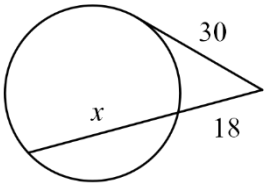

5.

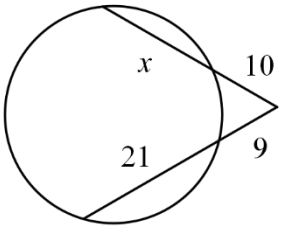

6.

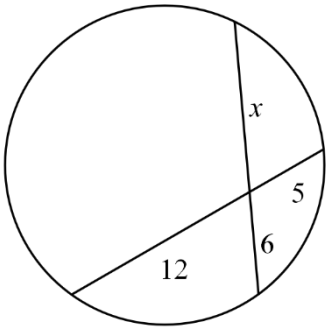

7.

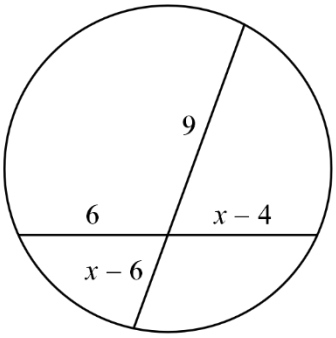

8.

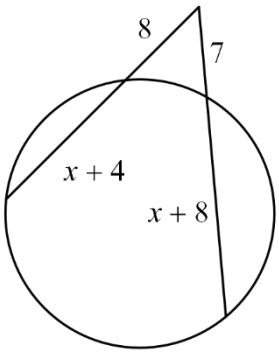

9.

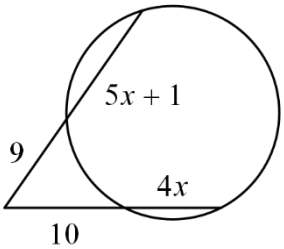

10.

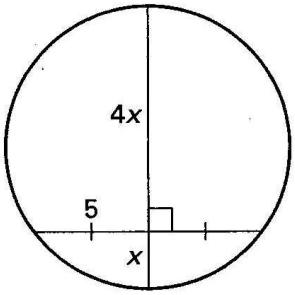

11.

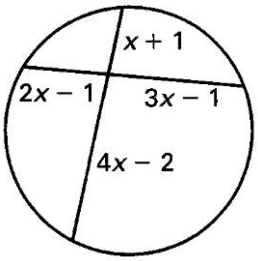

12.

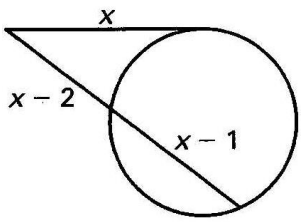

13.

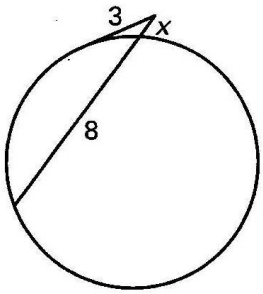

14.

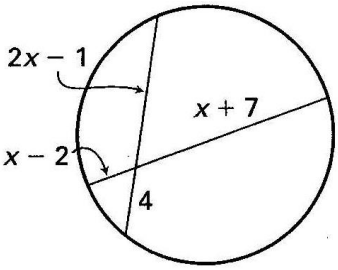

15.

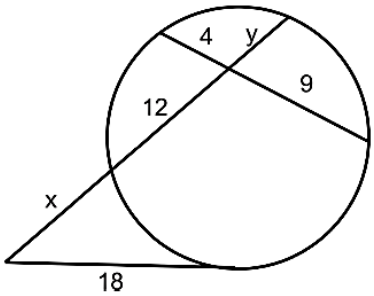

Find the values of x and y.